Name #

Draw a shape with ___ angles.	Draw a shape with ___ sides.
Draw a shape with ___ vertices.	Identify the shape: _____ 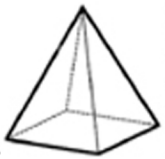
Identify the shape: _____ 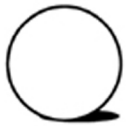	Identify the shape: _____ 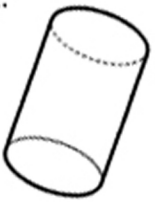
Identify the shape: _____ 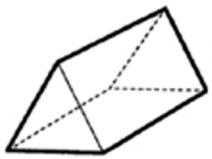	Identify the shape: _____ 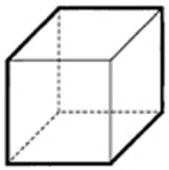

Word Bank:

sphere triangular prism cylinder

cube rectangular prism

Name #

Draw a shape with ___ angles.	Draw a shape with ___ sides.
Draw a shape with ___ vertices.	Identify the shape: _____ 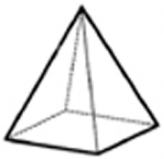
Identify the shape: _____ 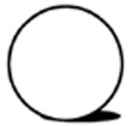	Identify the shape: _____ 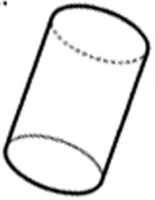
Identify the shape: _____ 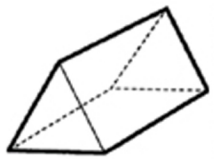	Identify the shape: _____ 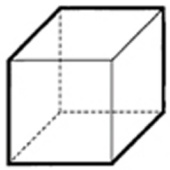

Word Bank:

sphere triangular prism cylinder

cube rectangular prism

Squarehead TEACHERS 3D Shapes 2